Q1.

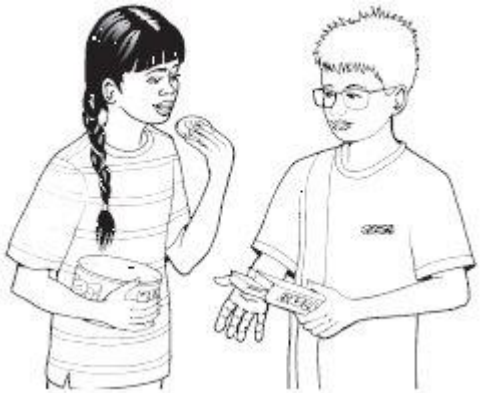

Sapna and Robbie have some biscuits.

Altogether they have **14** biscuits.

Sapna has **2 more** biscuits than Robbie.

How many biscuits do Sapna and Robbie each have?

Sapna ☐ **Robbie** ☐

1 mark

Q2.

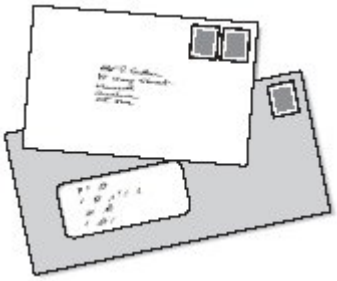

Two letters have a total weight of **120 grams**

One letter weighs **twice as much** as the other.

Write the weight of the **heavier** letter.

☐ **g**

1 mark

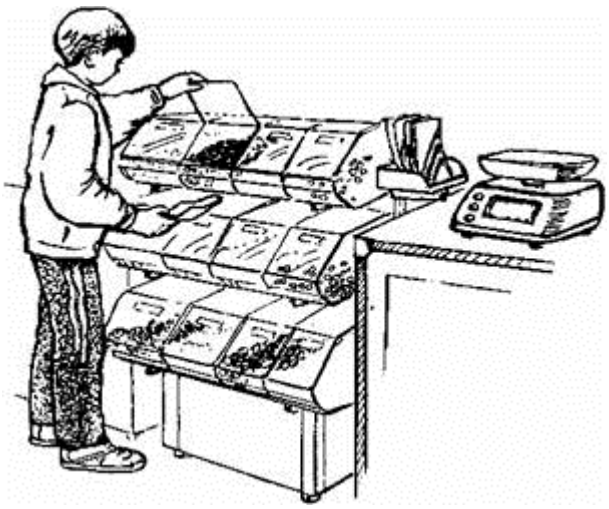

Q3.

Peanuts cost **60p** for **100 grams**.

What is the cost of **350 grams** of peanuts?

Show your **working**. You may get a mark

2 marks

Raisins cost **80p** for **100 grams**.

Jack pays **£2** for a bag of raisins.

How many **grams of raisins** does he get?

Show your **working**. You may get a mark

g

2 marks

Q4.

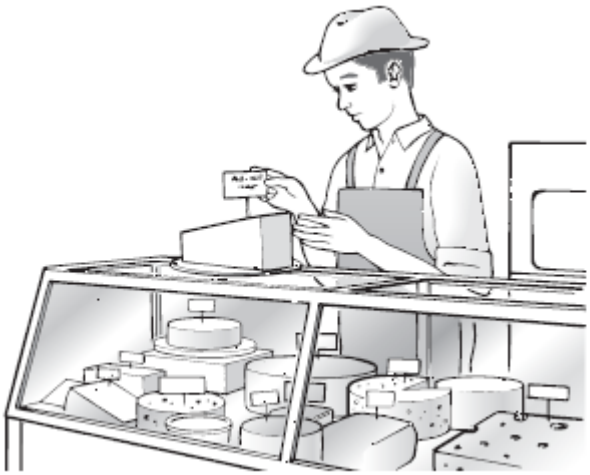

These are the prices of cheese in a shop.

Cheddar cheese 82p for 100 grams
Edam cheese 66p for 100 grams
Cottage cheese 45p for 100 grams

Mina buys **200g** of Cheddar cheese and **150g** of Edam cheese.

How much does she pay altogether?

Show your working

£

2 marks

Seb buys some cottage cheese for £1.35.

How many grams of cottage cheese does he get?

g

1 mark